RAGGRUPPAMENTI

RAGGRUPPA GLI ELEMENTI E COMPLETA LA TABELLA.

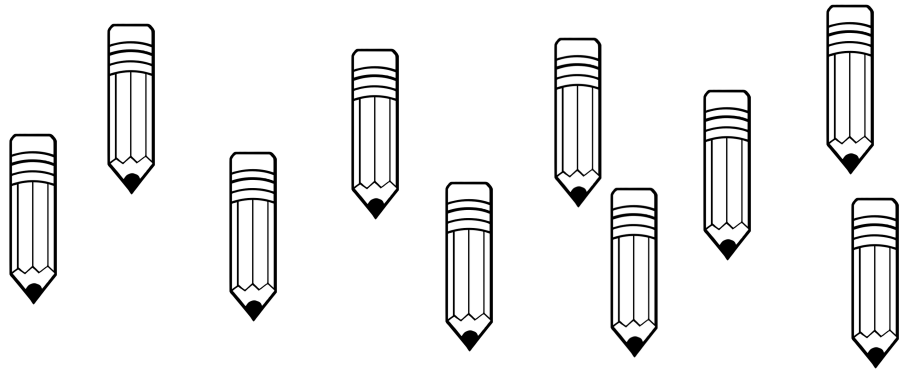

Gruppi da 6	Elementi rimasti

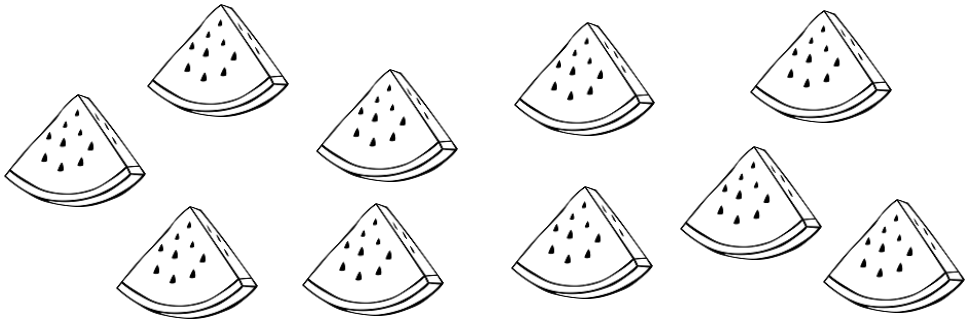

Gruppi da 7	Elementi rimasti

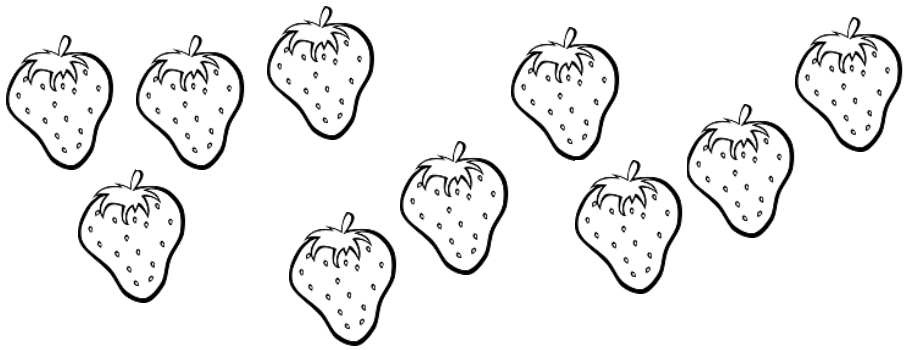

Gruppi da 8	Elementi rimasti

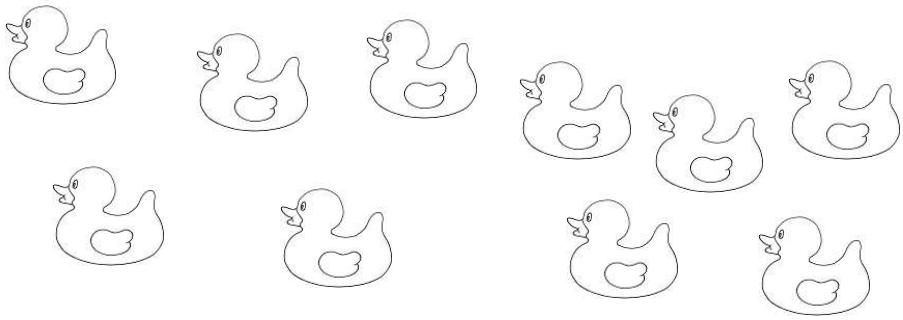

Gruppi da 9	Elementi rimasti